Turning Exercise – Part 2

Name: _____

1.

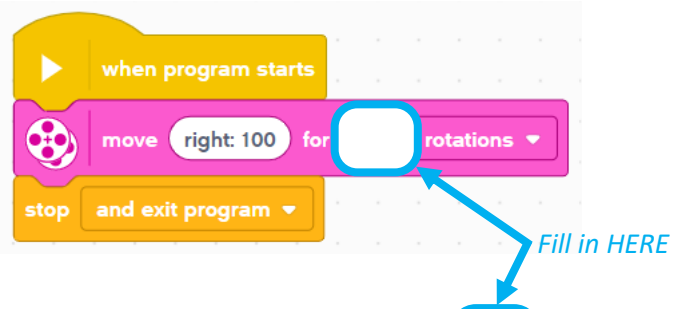

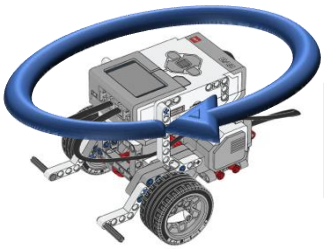

Estimate (guess) how many wheel-rotations do you need so that the robot makes **a full turn** (or, **1 robot turn**)?

1 robot turn

Use your estimated number ☐ to program your robot.

How far did your robot **turn**?

_____

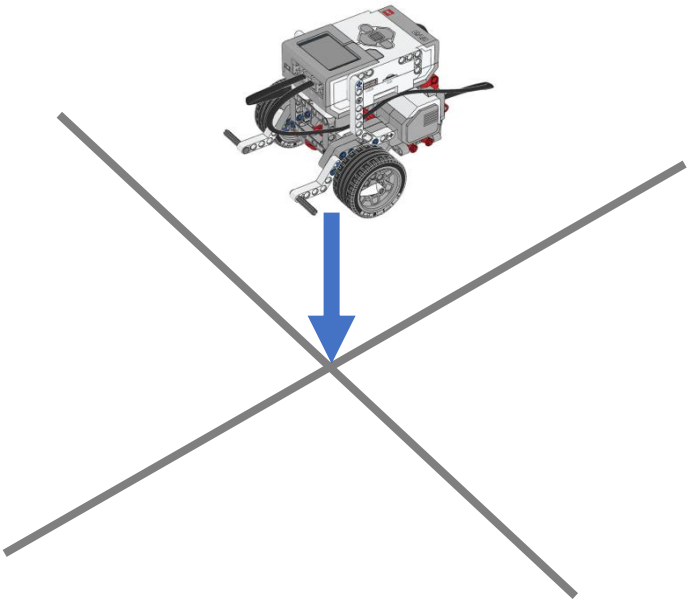

Hint for all tasks: *Use intersecting lines to place your robot in the center.*

🅭 2022 Dr. Krista Francis & Stefan Rothschuh

2.

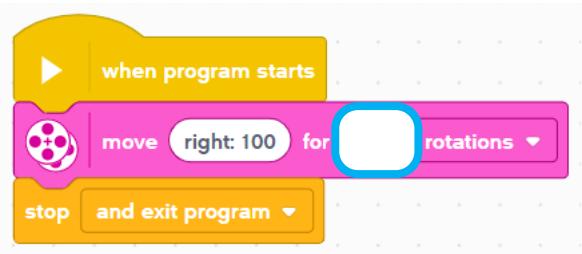

Estimate (guess) how many wheel rotations you will need to make the robot **turn 1 ½** (one and a half) times?

Use your estimated number ☐ to program your robot.

How far did your robot turn?

_____

3. Fill in the table.

Wheel ROTATIONS: **Write down the # of wheel rotations**	**Robot TURNS:** **Write down how far your robot turns**
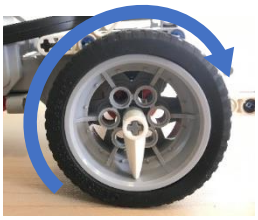	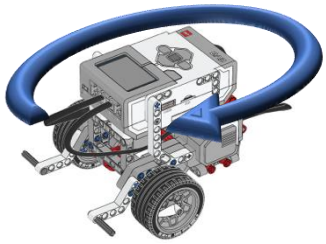
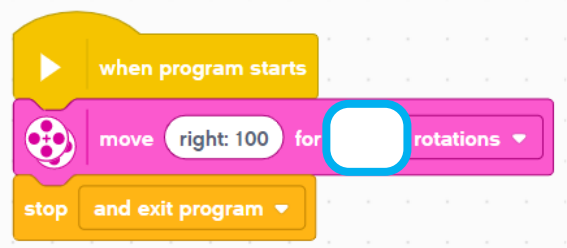	**1** (a full turn)

© 2022 Dr. Krista Francis & Stefan Rothschuh

Wheel ROTATIONS: **Write down the # of wheel rotations**	**Robot TURNS:** **Write down how far your robot turns**
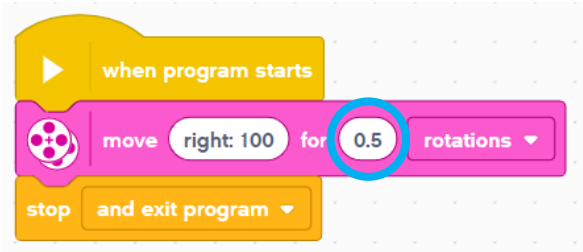	_____
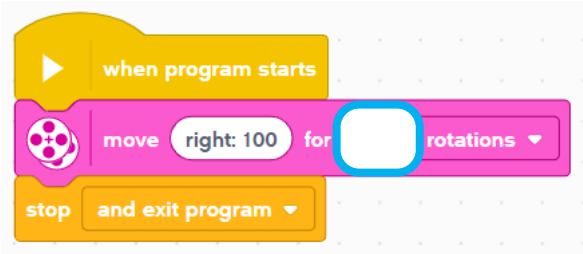	**½** (half a turn)
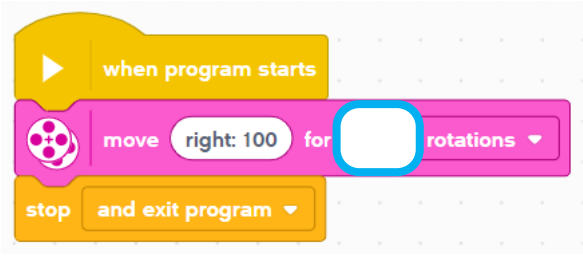	**3** (three full turns)
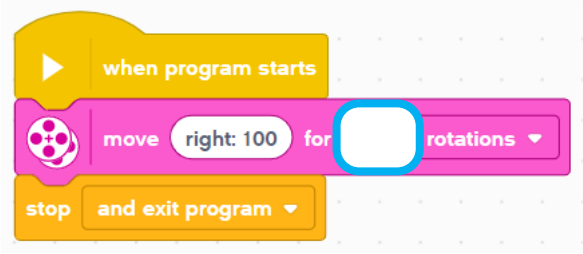	_____ (choose the number of turns)
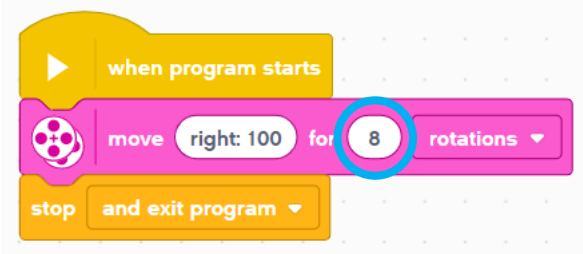	_____

© 2022 Dr. Krista Francis & Stefan Rothschuh